Jelly Bean Count

Write each color of jelly bean in a box below. Place your jelly beans in the row next to their color. Move them one by one and color the jelly bean under them. Count to see how many of each color you have and write the answer at the end of the row. Then, complete questions below.

		Total

Which color do you have the most of? _____

Which color do you have the least of? _____

How many jelly beans do you have in all? _____

www.MATCreate.com

Jelly Bean Numbers

Read the amount listed on each jelly bean.
Then place that many inside the jelly bean outline.

one

two

three

four

five

six

seven

eight

nine

ten

MATCreate

Jelly Bean Estimation

Estimate how many jelly beans can fit into each jelly bean outline. WRite down your guess. Then fill the jelly bean outlines with jelly beans and write down the correct answer.

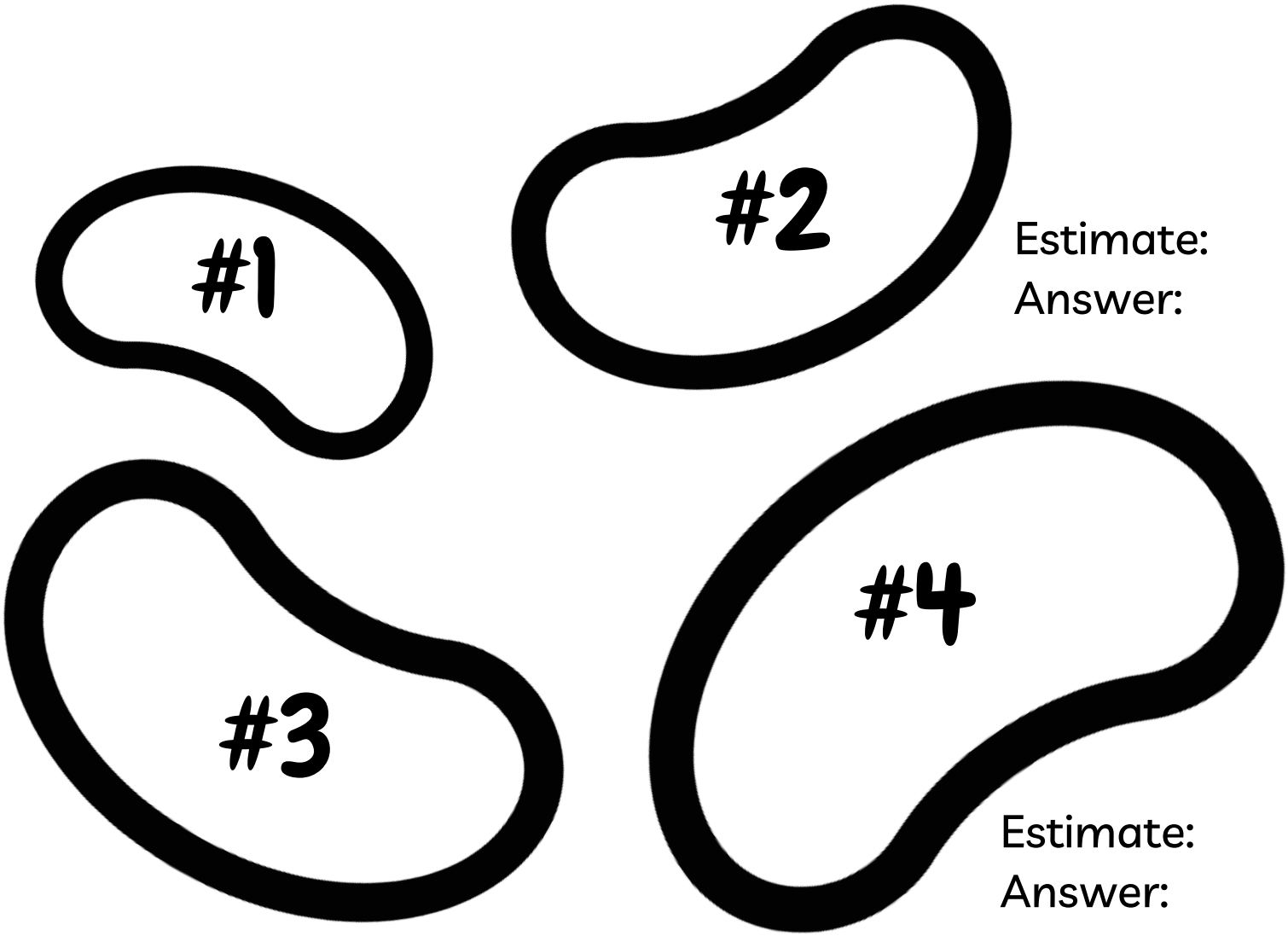

Estimate:
Answer:

Estimate:
Answer:

Estimate:
Answer:

Estimate:
Answer:

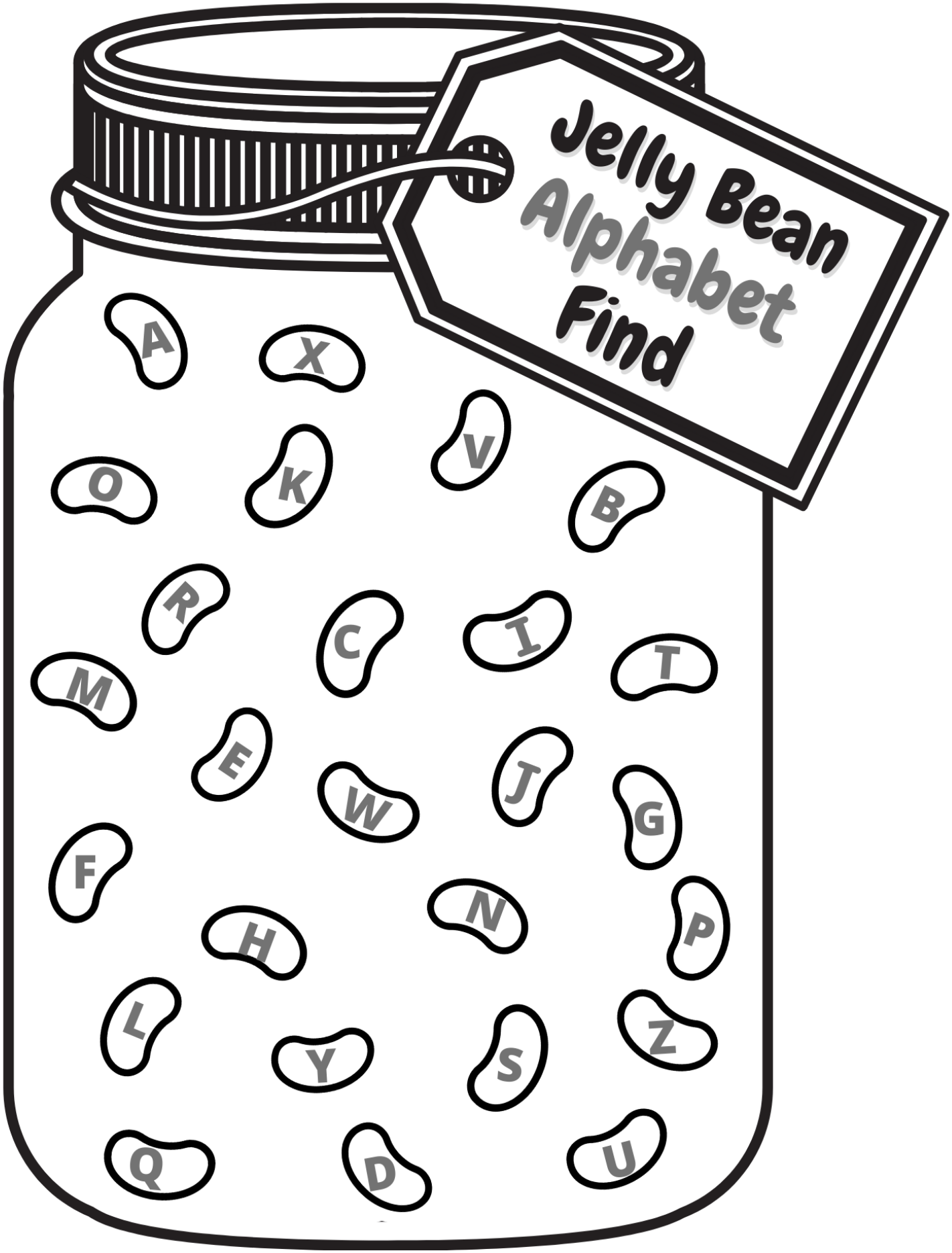

www.MATCreate.com

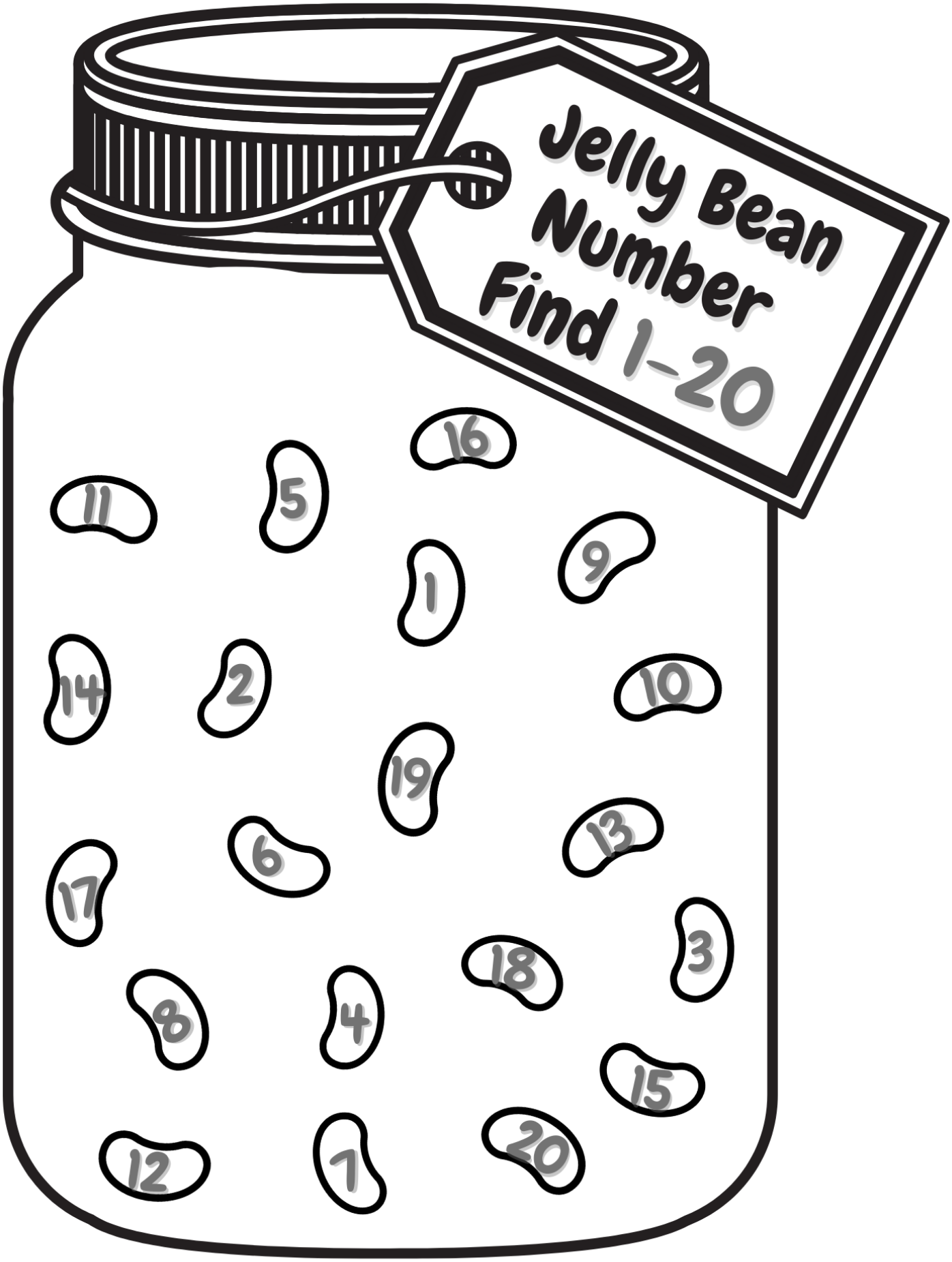

www.MATCreate.com

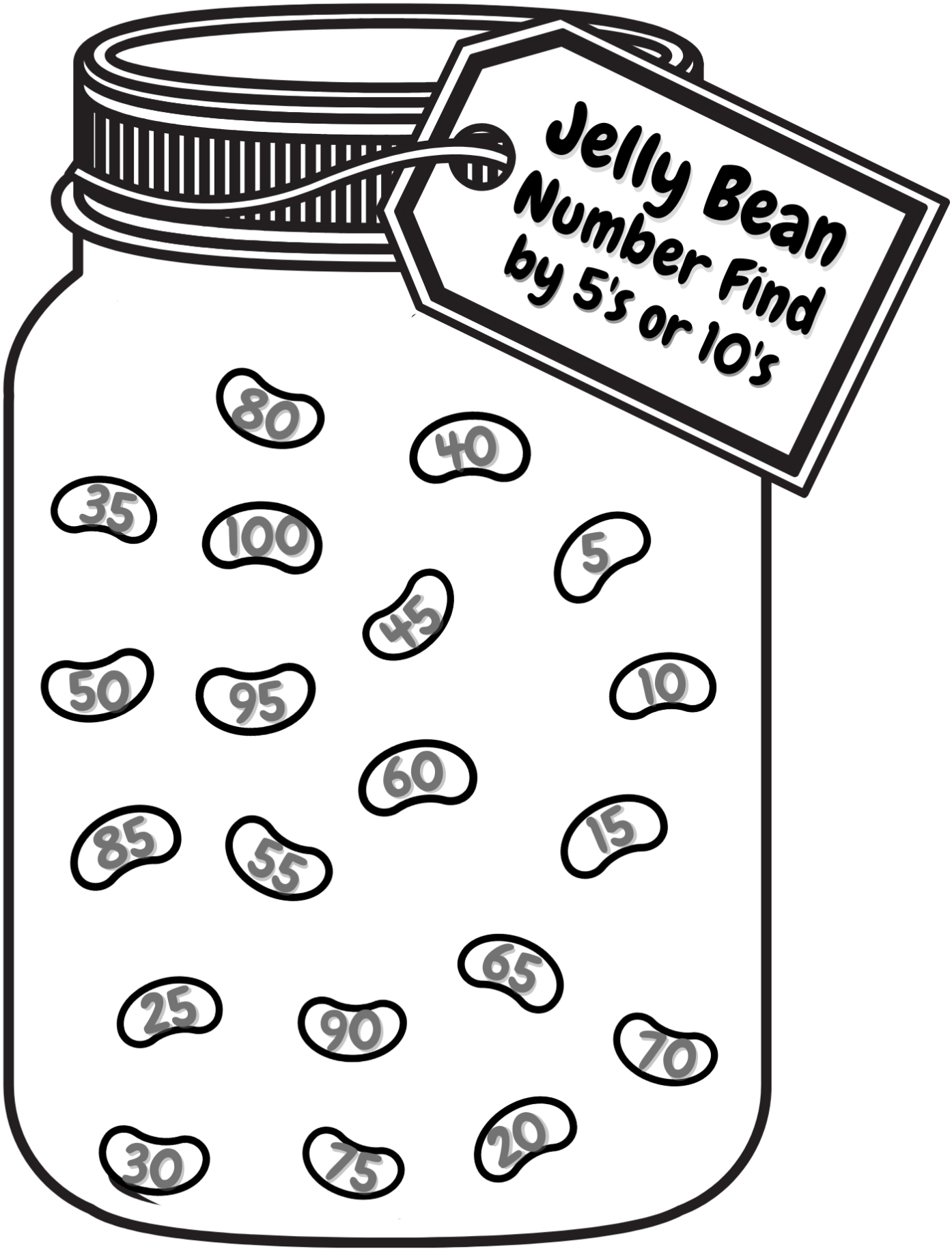

www.MATCreate.com

Buying Jelly Beans

Each jelly bean cost 1 cent. In the boxes, show how many jelly beans you can buy with each coin.

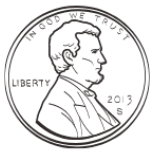

1¢

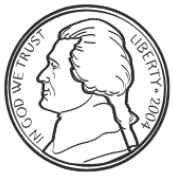

5¢

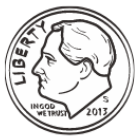

10¢

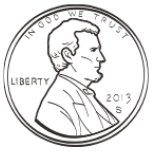

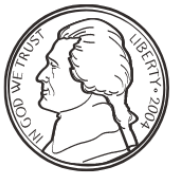

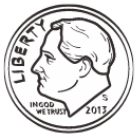

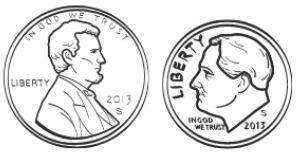

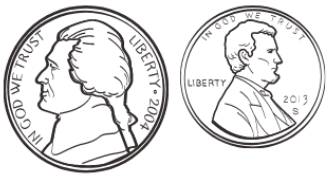

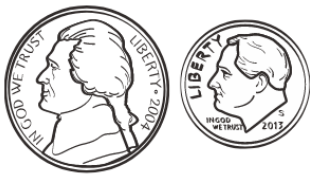

Jelly Bean Addition

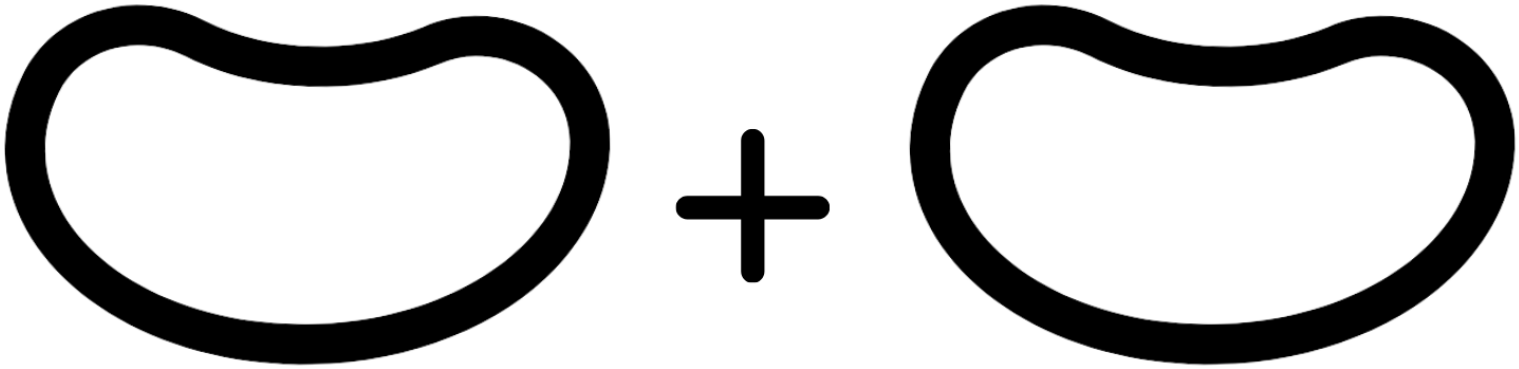

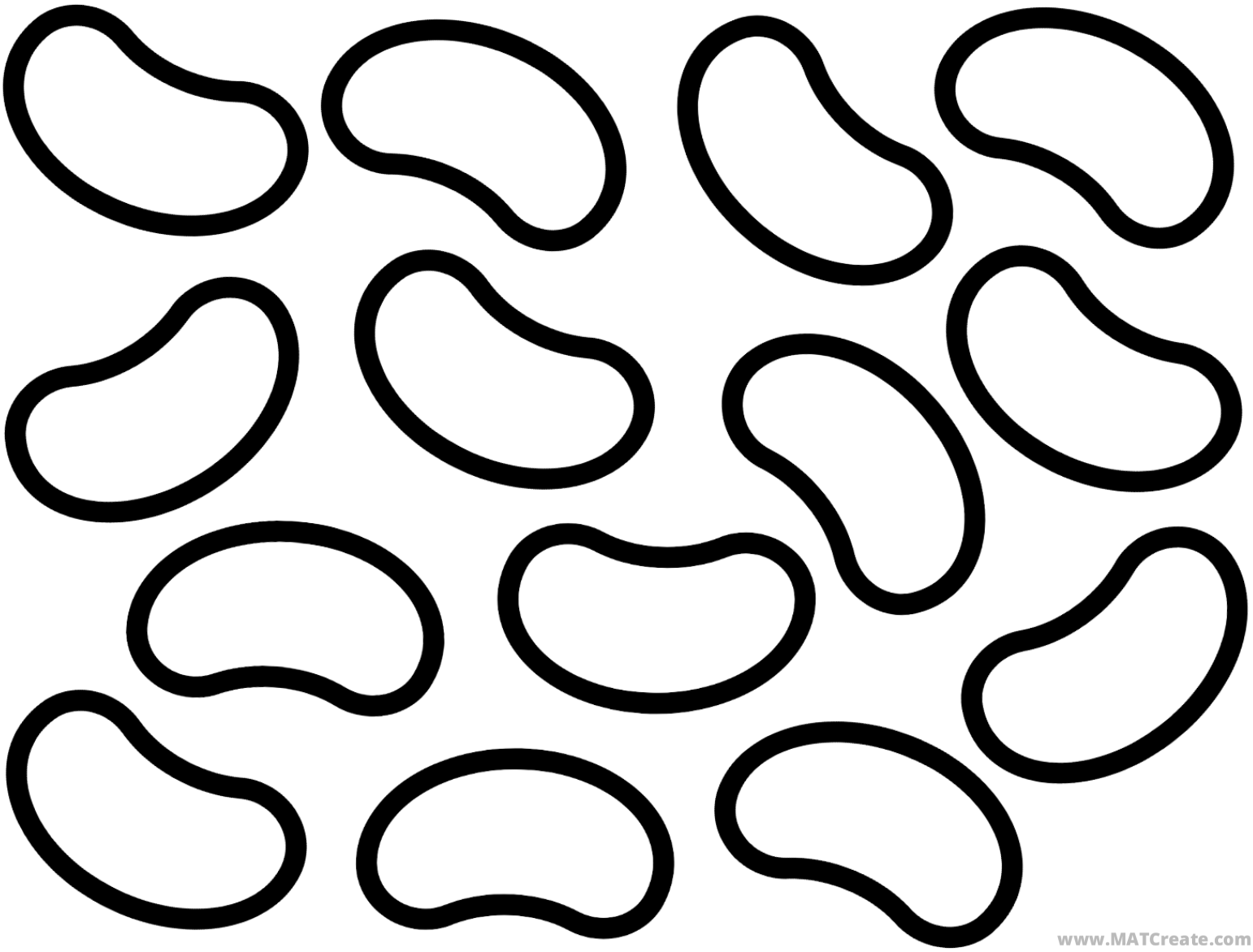

Write your addition problems below. Then, use the big jelly beans to help you add. Make each number in the big jelly beans. Then add them together by counting.

www.MATCreate.com

Jelly Bean Subtraction

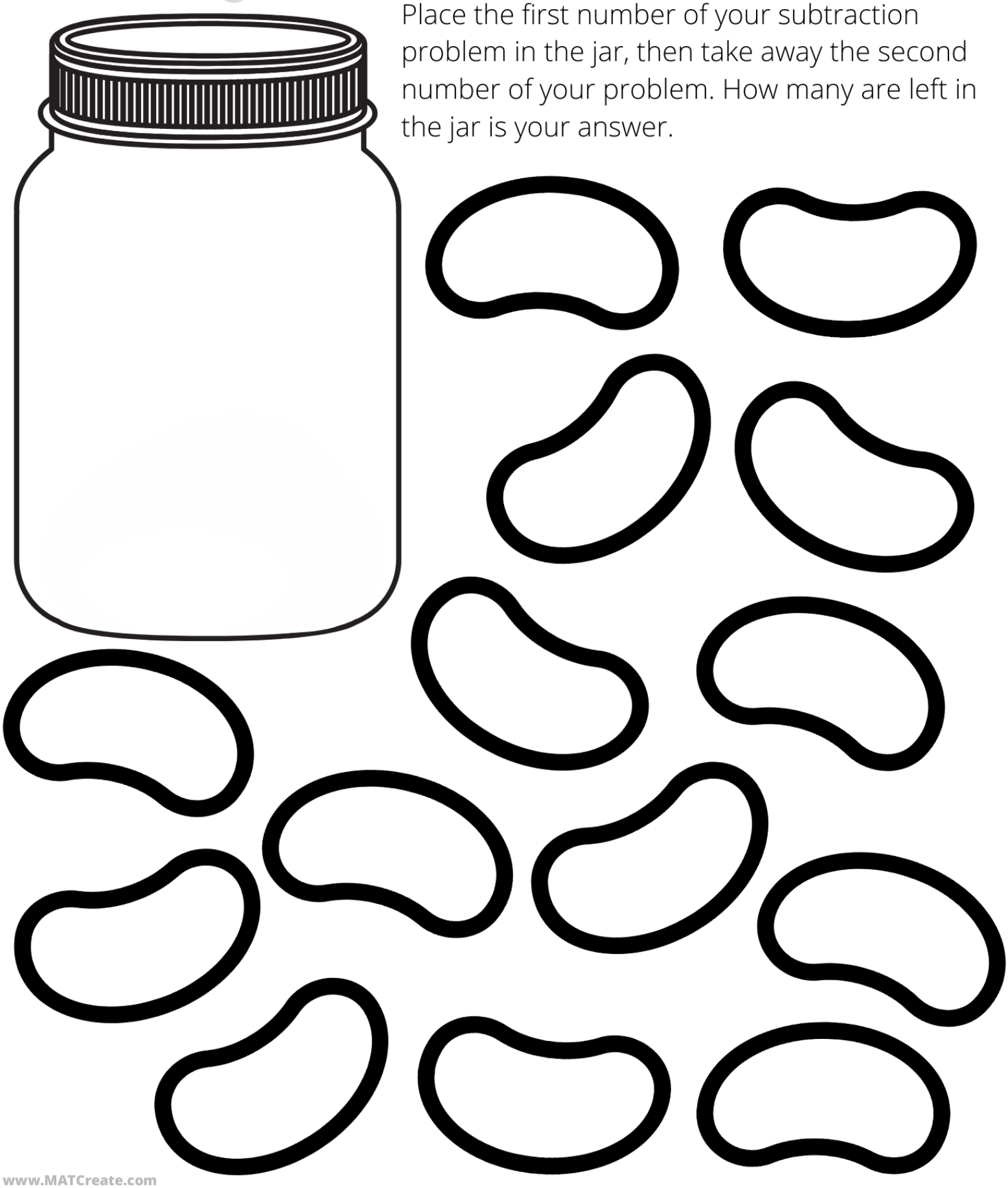

Place the first number of your subtraction problem in the jar, then take away the second number of your problem. How many are left in the jar is your answer.

www.MATCreate.com